WORKSHEET HEART

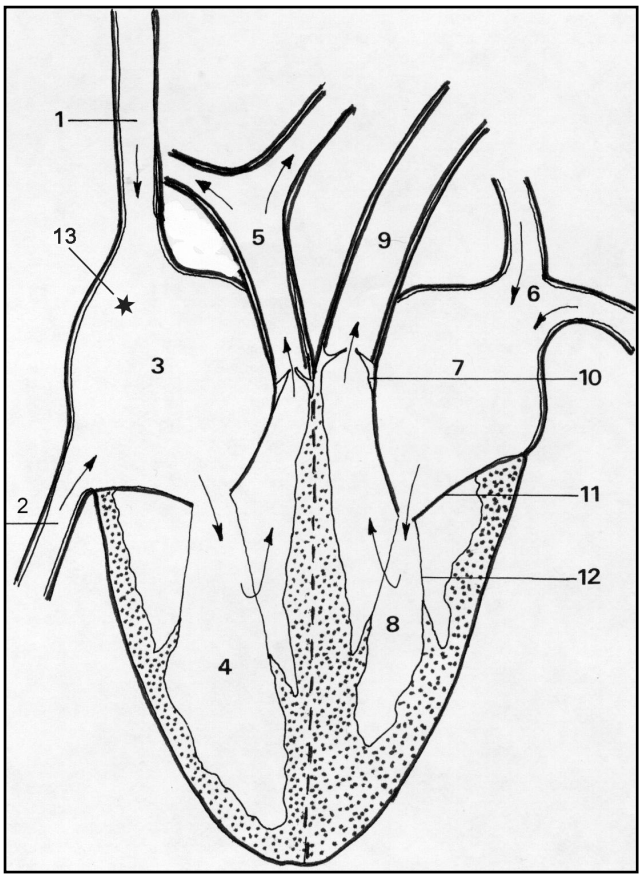

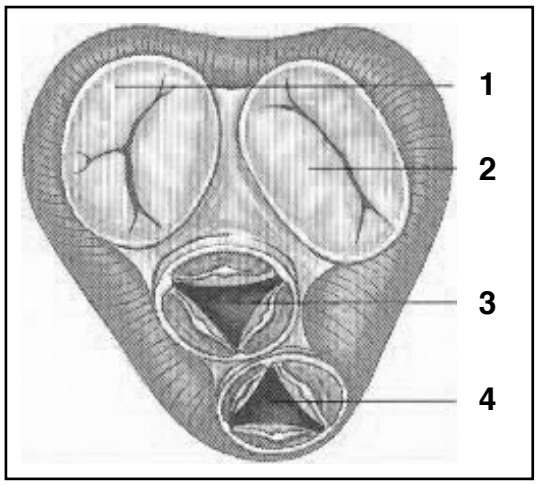

nr	name	between nrs
		and
		and
		and
		and

nr	name	function
1		
2		
3		
4		
5		
6		
7		
8		
9		
10		
11		
12		
13		

WORKSHEET CIRCULATION

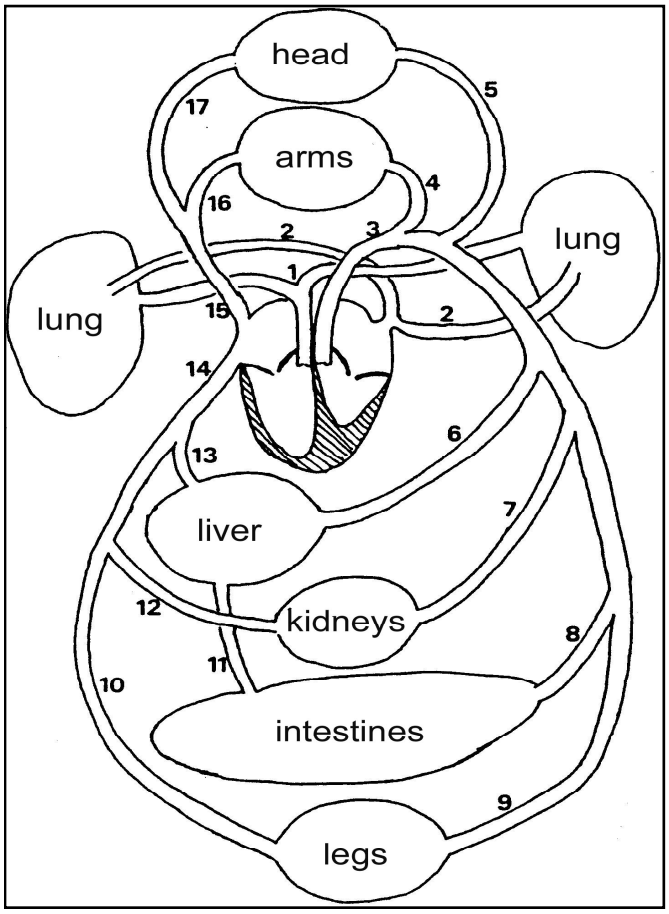

use red arrows in the picture above from organ to organ (Q 5b)

nr	name (Q 5a)
1	
2	
3	
4	
5	
6	
7	
8	
9	
10	
11	
12	
13	
14	
15	
16	
17	

organ passed (Q 5c)	what happens to the blood in this organ (Q 5c)
small intestine	
kidneys	